NAME _____ DATE _____

WAYS TO MAKE 10!

Complete the number bond and number sentence.

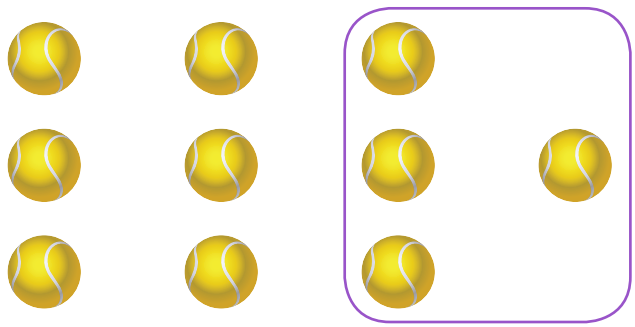

Example:

Circle 4. How many more does 4 need to make 10?

10 → 4, 6

4 + 6 = 10

6 + 4 = 10

1)

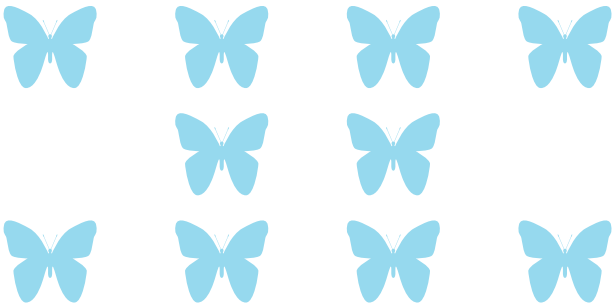

Circle 2. How many more does 2 need to make 10?

10 → ☐, ☐

☐ + 8 = 10

☐ + 2 = 10

2)

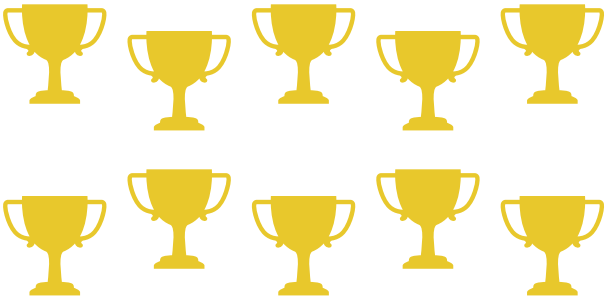

Circle 3. How many more does 3 need to make 10?

10 → ☐, ☐

3 + ☐ = 10

☐ + 3 = ☐

3)

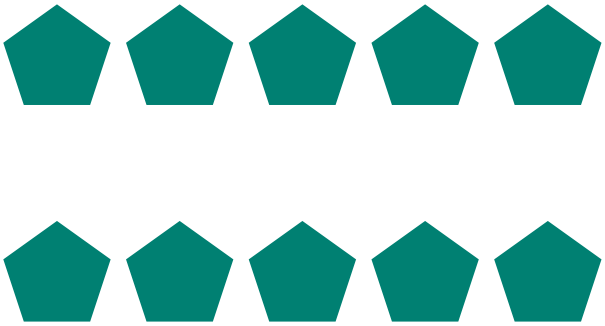

Circle 5. How many more does 5 need to make 10?

10 → ☐, ☐

5 + ☐ = 10

5 + ☐ = 10

edubuzzkids.com © 2013. All Rights Reserved.